SANGAM SKM COLLAGE - NADI
YEAR 12 APPLIED TECHNOLOGY
WORKSHEETS
WEEK 4 2021

14/06/21 – 18/06/21

General Safety

Identify and circle as many Personal Protective Equipment terms in the word search puzzle shown below.

I	A	E	V	J	T	M	D	T	U	N	B	S	X	B	I	K	U	I	T	X	X	L	M
H	C	E	H	S	J	R	H	S	E	S	S	A	L	G	Y	T	E	F	A	S	G	U	P
C	O	V	B	A	R	R	M	E	S	Y	H	L	O	M	Y	F	T	G	D	S	Y	J	U
H	V	C	Z	C	O	V	E	R	A	L	L	S	P	B	U	K	V	W	P	L	J	P	F
I	L	X	B	K	O	Q	B	O	T	H	K	U	Q	K	O	Y	Q	J	P	O	U	A	C
F	E	G	R	O	T	A	R	I	P	S	E	R	E	S	Z	U	R	S	D	J	C	T	O
I	Q	L	R	P	V	M	W	Q	O	H	V	Q	S	A	R	I	T	P	F	E	M	H	L
U	Q	F	B	R	D	E	J	F	D	A	K	J	H	M	W	T	G	J	S	N	M	A	M
R	K	P	P	E	Y	Z	T	J	Q	X	A	F	C	T	C	H	S	H	Q	W	A	K	W
S	K	M	Q	K	N	G	B	S	K	N	H	G	U	S	M	X	I	E	Q	K	H	N	I
E	T	V	C	U	U	V	J	F	L	L	N	B	G	U	R	E	D	X	V	O	I	K	I
O	T	N	Y	Y	S	O	V	C	G	L	W	D	B	D	L	B	T	Y	Q	W	M	C	C
H	E	S	N	S	B	S	Q	A	C	U	F	U	P	D	S	C	K	H	Z	Q	L	C	U
S	T	E	K	C	A	J	T	N	A	D	R	A	T	E	R	E	R	I	F	R	N	Q	F
E	E	N	V	N	P	R	L	A	E	J	U	Y	J	W	Y	B	Q	R	U	R	M	C	T
O	E	R	Y	A	S	E	V	O	L	G	T	N	A	T	S	I	S	E	R	T	U	C	D
T	I	E	A	R	P	L	U	G	S	G	M	B	N	W	W	T	P	N	K	C	M	N	N
L	C	N	S	W	H	D	C	K	R	P	A	Y	O	S	Q	K	G	L	O	T	P	I	J
E	L	Q	W	A	Q	Y	O	O	Z	M	I	N	F	L	W	H	E	U	W	Y	O	Q	T
E	V	E	R	O	T	A	H	D	R	A	H	L	Q	E	N	O	M	E	X	H	O	O	D
T	Z	H	A	N	Y	H	N	A	U	L	M	A	U	E	L	K	Y	C	G	C	S	N	D
S	I	W	A	V	C	A	A	G	T	S	B	S	P	V	N	G	V	C	O	I	V	C	V
I	J	F	P	E	H	T	J	H	Z	H	B	T	U	E	M	B	E	K	Q	B	X	U	D
I	Q	T	L	L	X	D	T	H	X	V	Z	Y	A	S	G	J	H	T	V	A	Q	P	Y

Elements of Design

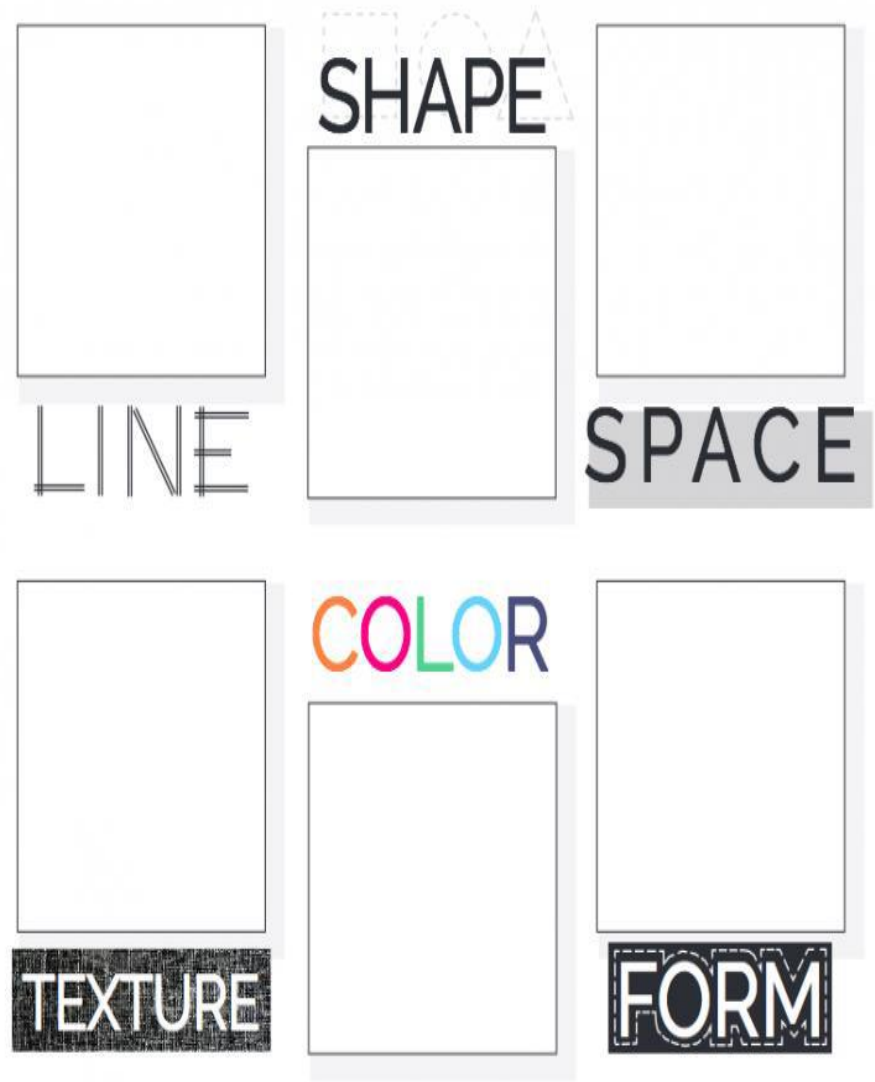

Draw examples of elements of design in the space provided.

Atomic Structure

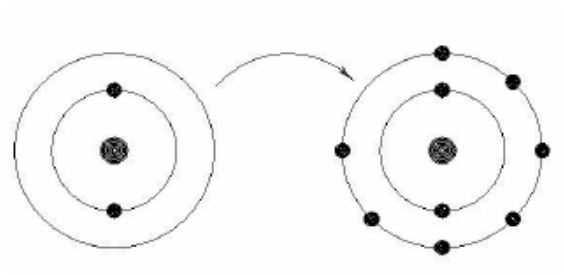

Identify the types of Primary Bonds in the pictures given below.

1. _____

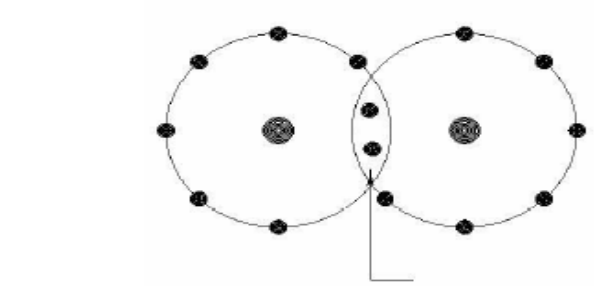

2. _____

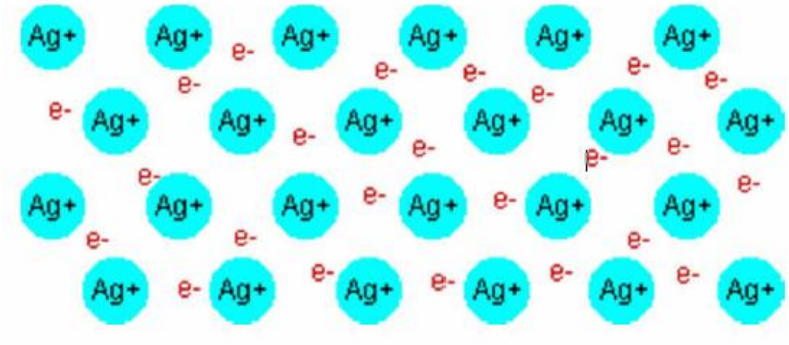

3. _____

Personal Protective Equipment's

Draw the common types of Equipment's given below.

1. Hand Gloves
2. Safety Shoes
3. Safety Goggles
4. Dust Musk